Name Date

WHO HAS MOST? TO £5 SHEET 1

Work out how much money is in each box, then use the correct symbol: >, < or = to show whether Newton or Quadra has the most money.

Newton 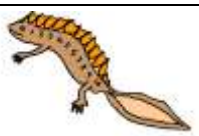	Symbol	Quadra 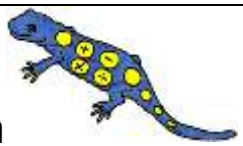
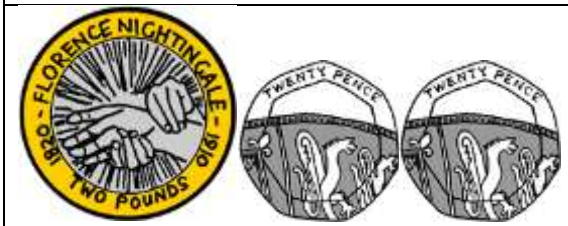 £2.40	<	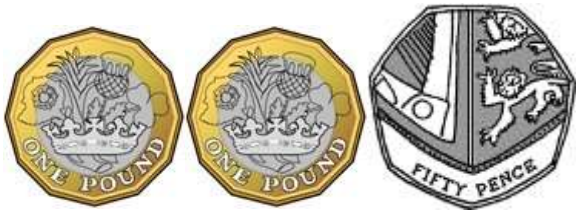 £2.50
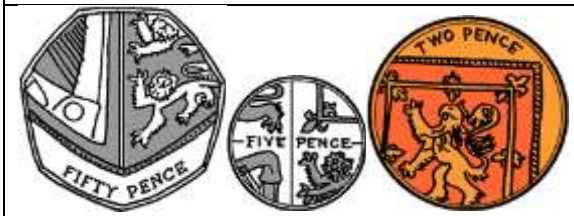		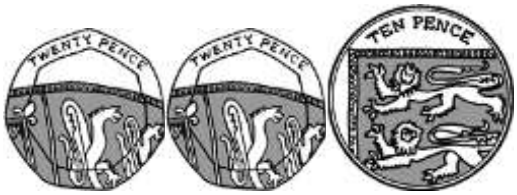
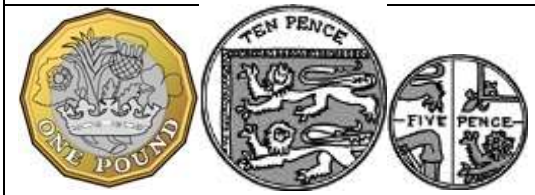		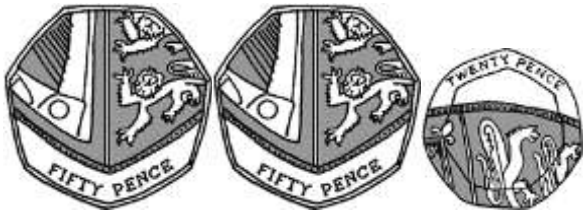
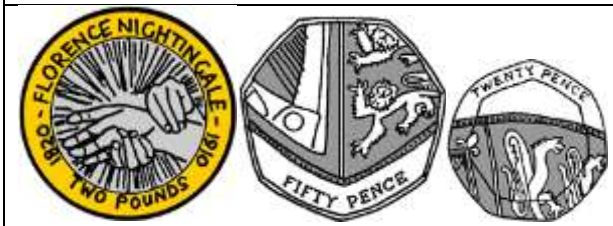		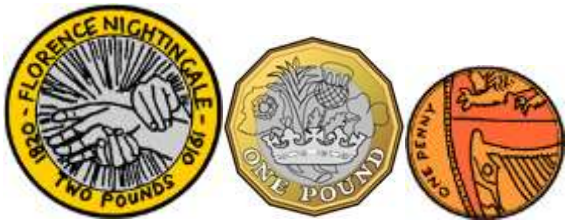
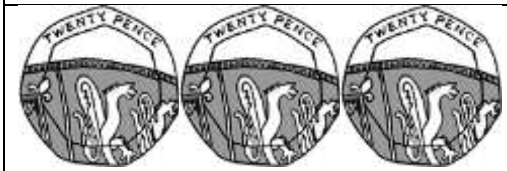		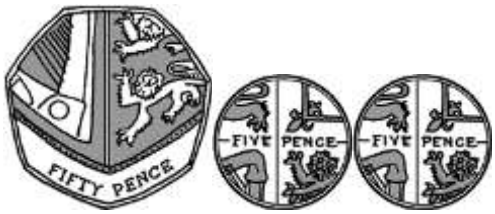

Free Math sheets, Math games and Math help
MATH-SALAMANDERS.COM

Name Date

WHO HAS MOST? TO £5 SHEET 1 ANSWERS

Newton	Symbol	Quadra
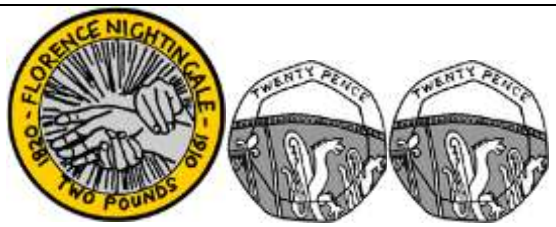 £2.40	<	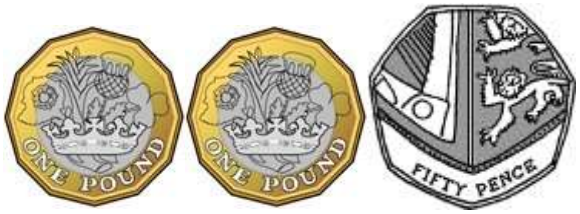 £2.50
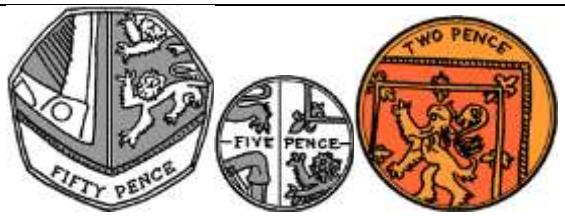 57p	>	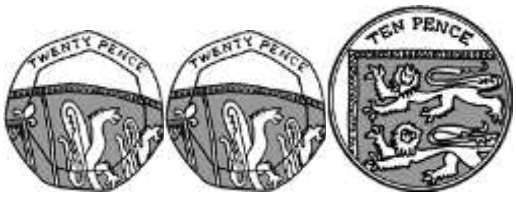 50p
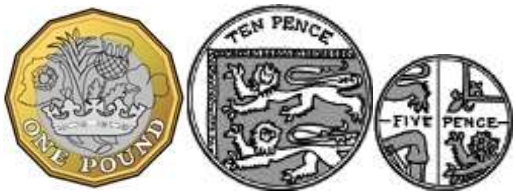 £1.15	<	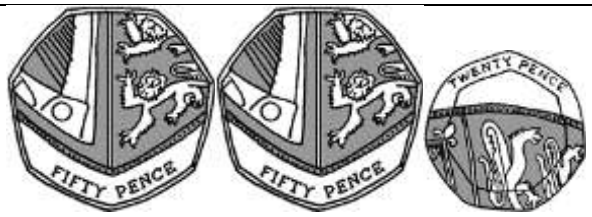 £1.20
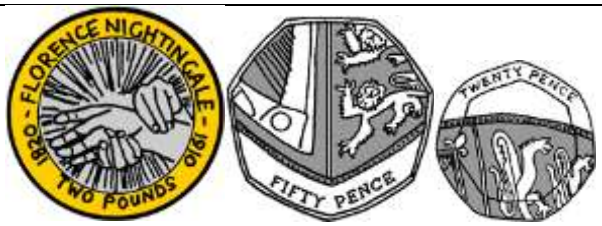 £2.70	<	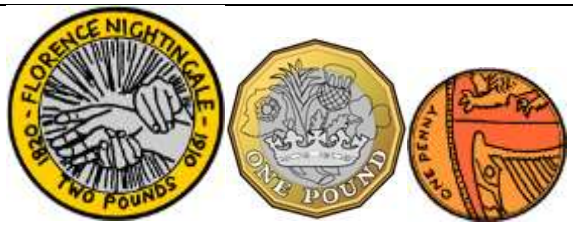 £3.02
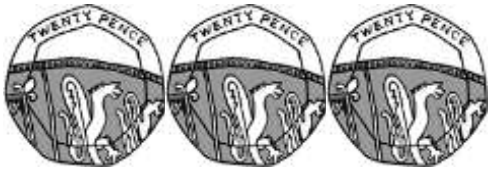 60p	=	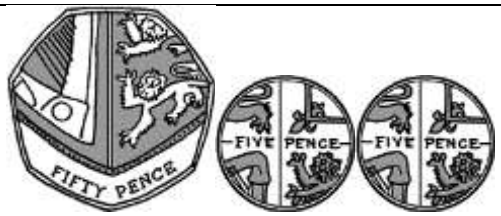 60p

Free Math sheets, Math games and Math help
MATH-SALAMANDERS.COM