2D Shape

Match

L.O. Match shapes to their names

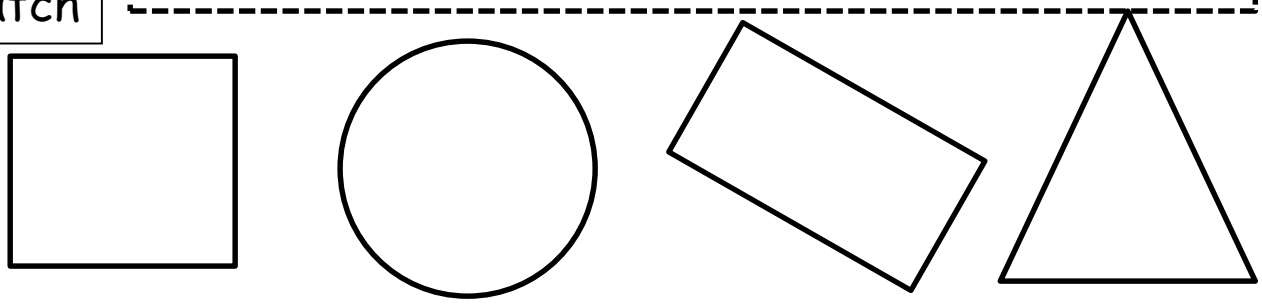

circle	square	rectangle	triangle

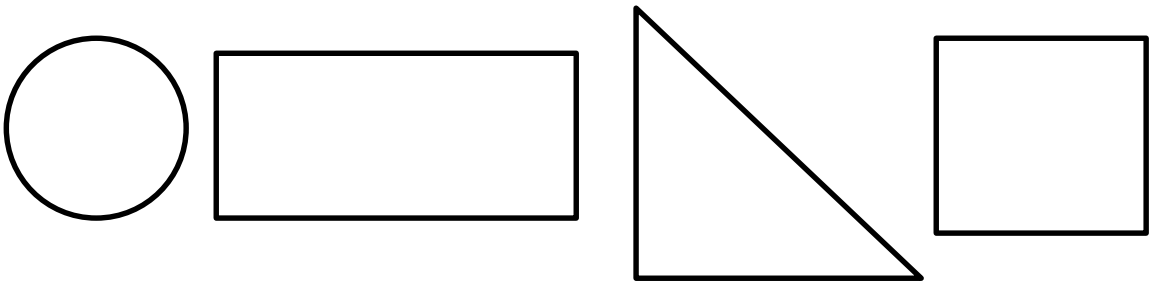

How many sides and corners? Write the number of sides under the shape and the number of corners inside the shape.

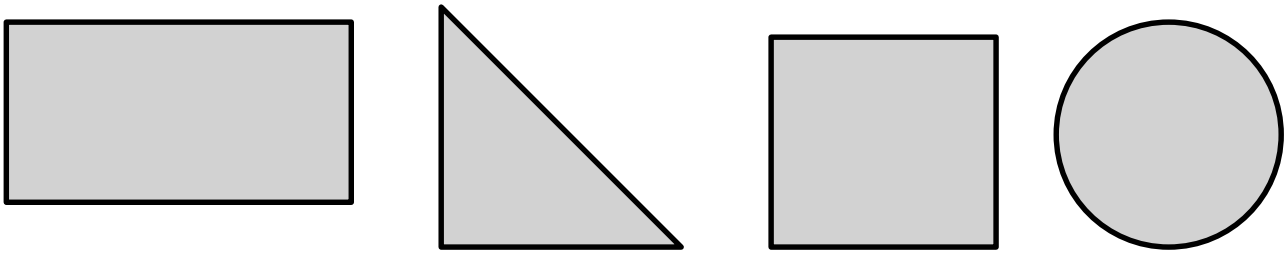

_____ _____ _____ _____

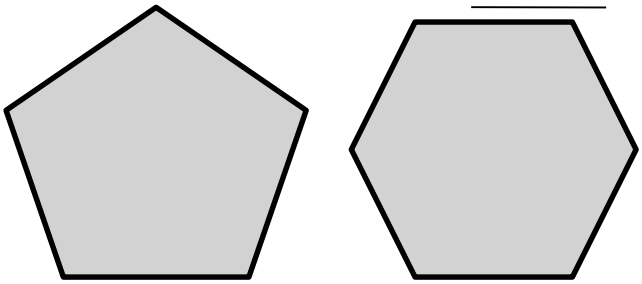

_____ _____