Name : _____ Score : _____

Drawing shapes

Draw any closed shape in each grid with the following Perimeter.

1) Perimeter = 24 units

2) Perimeter = 19 units

3) Perimeter = 22 units

4) Perimeter = 16 units

5) Perimeter = 20 units

6) Perimeter = 14 units

7) Perimeter = 12 units

8) Perimeter = 10 units

9) Perimeter = 13 units

Draw 3 different closed shapes with the Perimeter 18 units.

10)

11)

12)