Draw circles to complete the part-whole model.

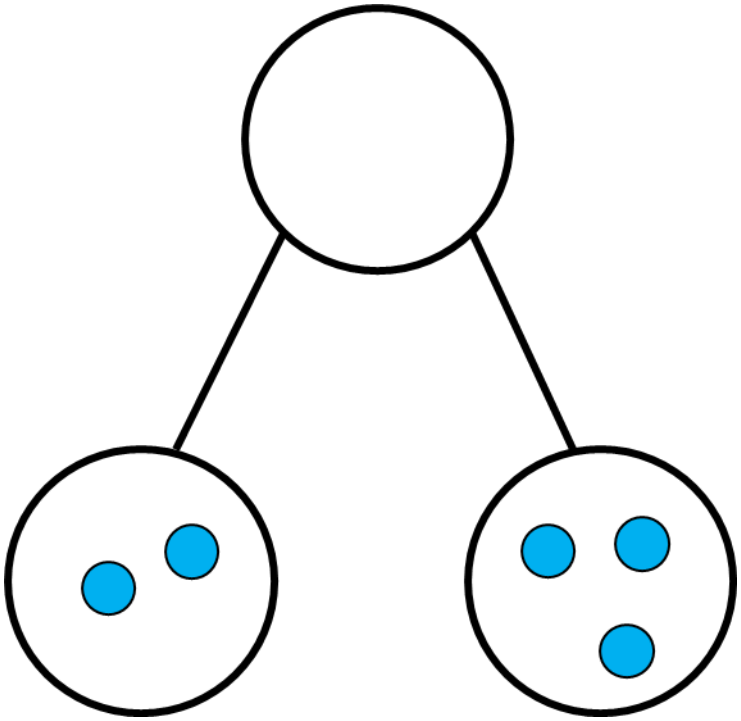

Complete the part-whole model.

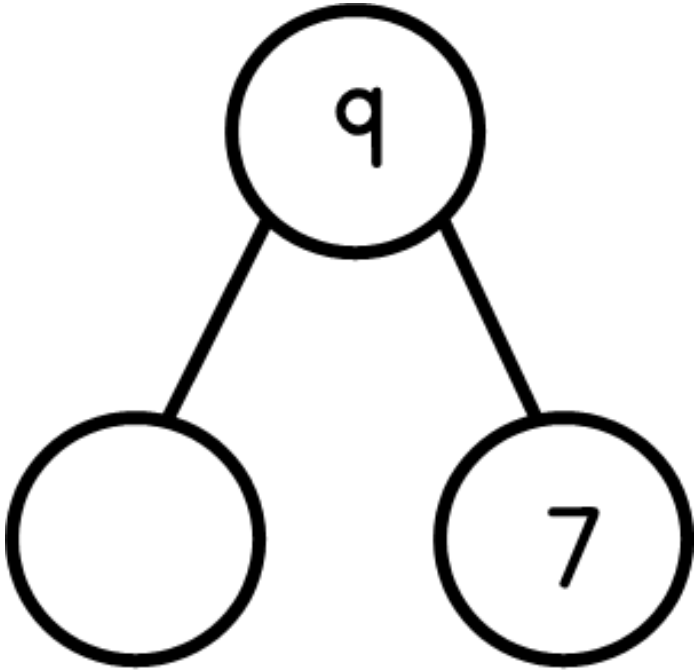

Complete the part-whole models.

Find two different ways.

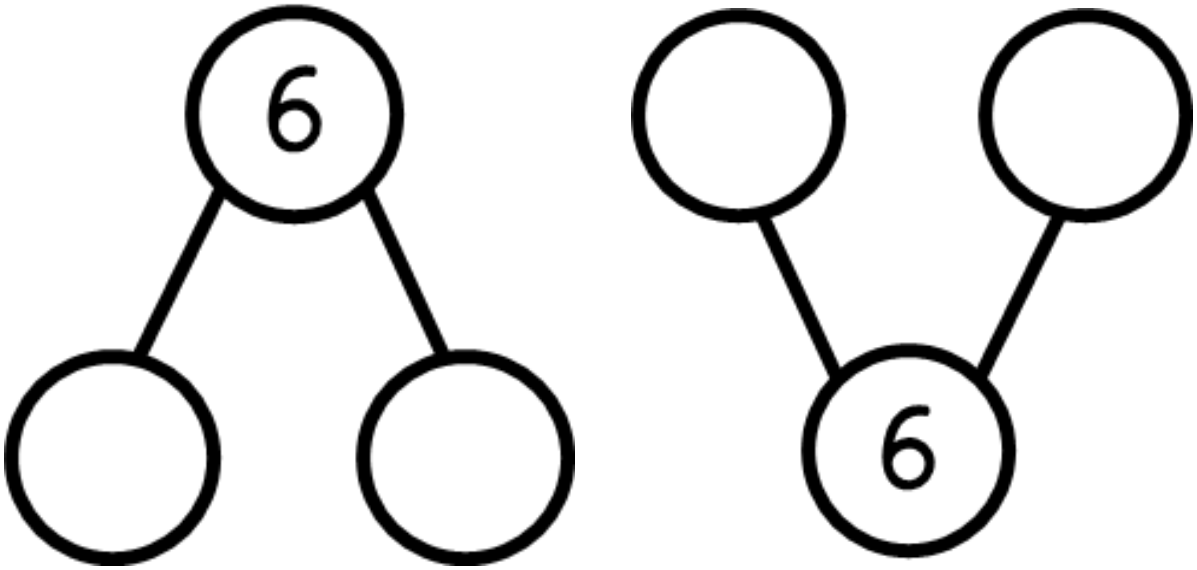

Use the picture to complete the number sentence.

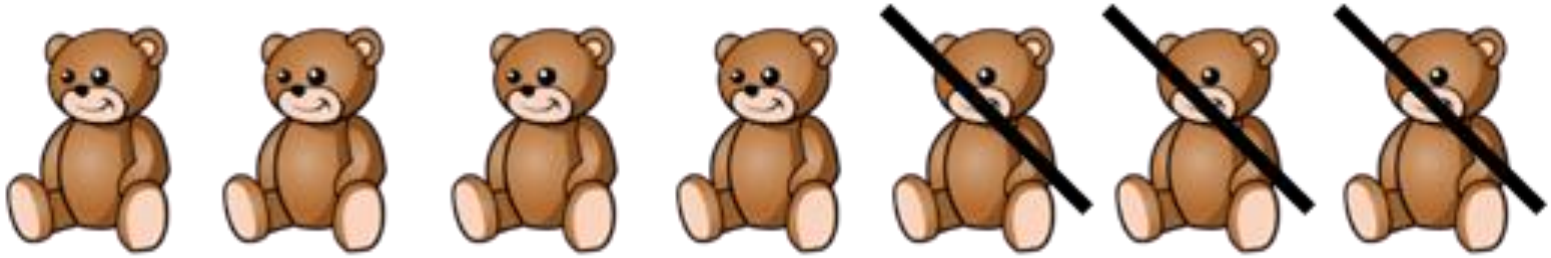

7 − ☐ = ☐

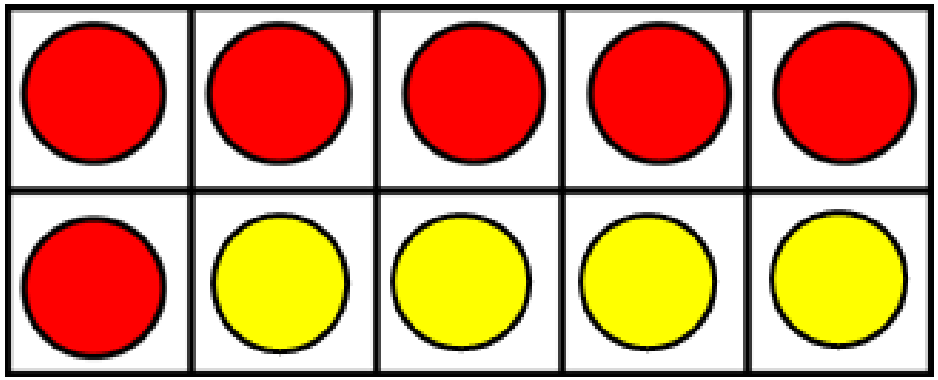

Complete the number sentence.

$$10 = 6 + \square$$

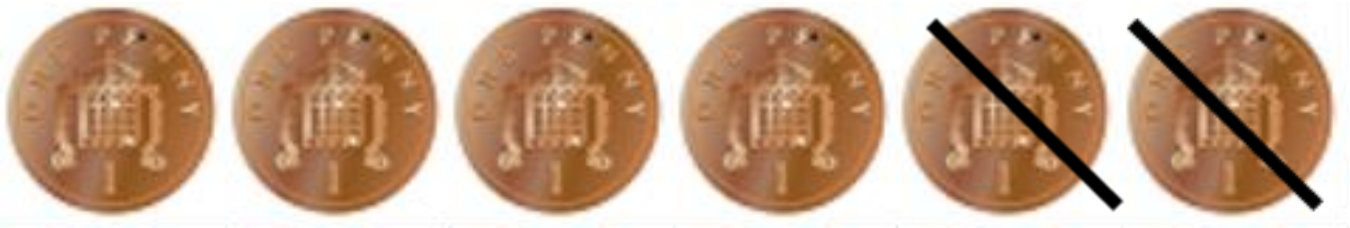

Jack has 6 pennies.

He spends 2 pennies.

How many pennies does he have left?

Jack has ___ pennies left.

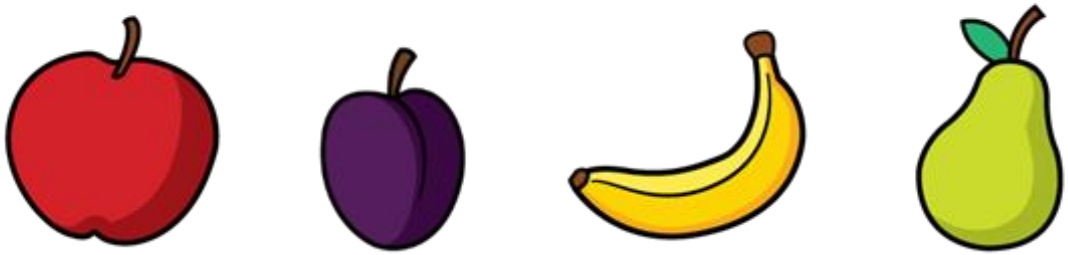

Ted spends 10p.

Circle the 2 items he buys.

5p 3p 6p 7p

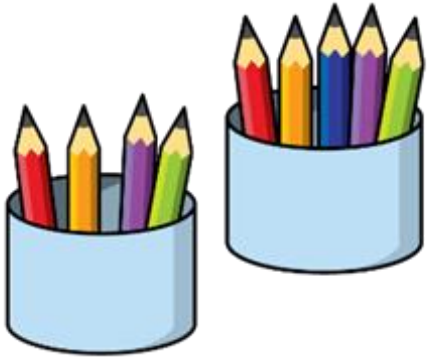

Use the picture to help you complete these number sentences.

$4 + 5 = \square$

$5 + \square = 9$

$\square = 4 + 5$

$4 = 9 - \square$

Use <, = or > to complete these number sentences.

$5 + 3$ ◯ $4 + 3$

$10 - 0$ ◯ $10 - 2$