All about the Number 11

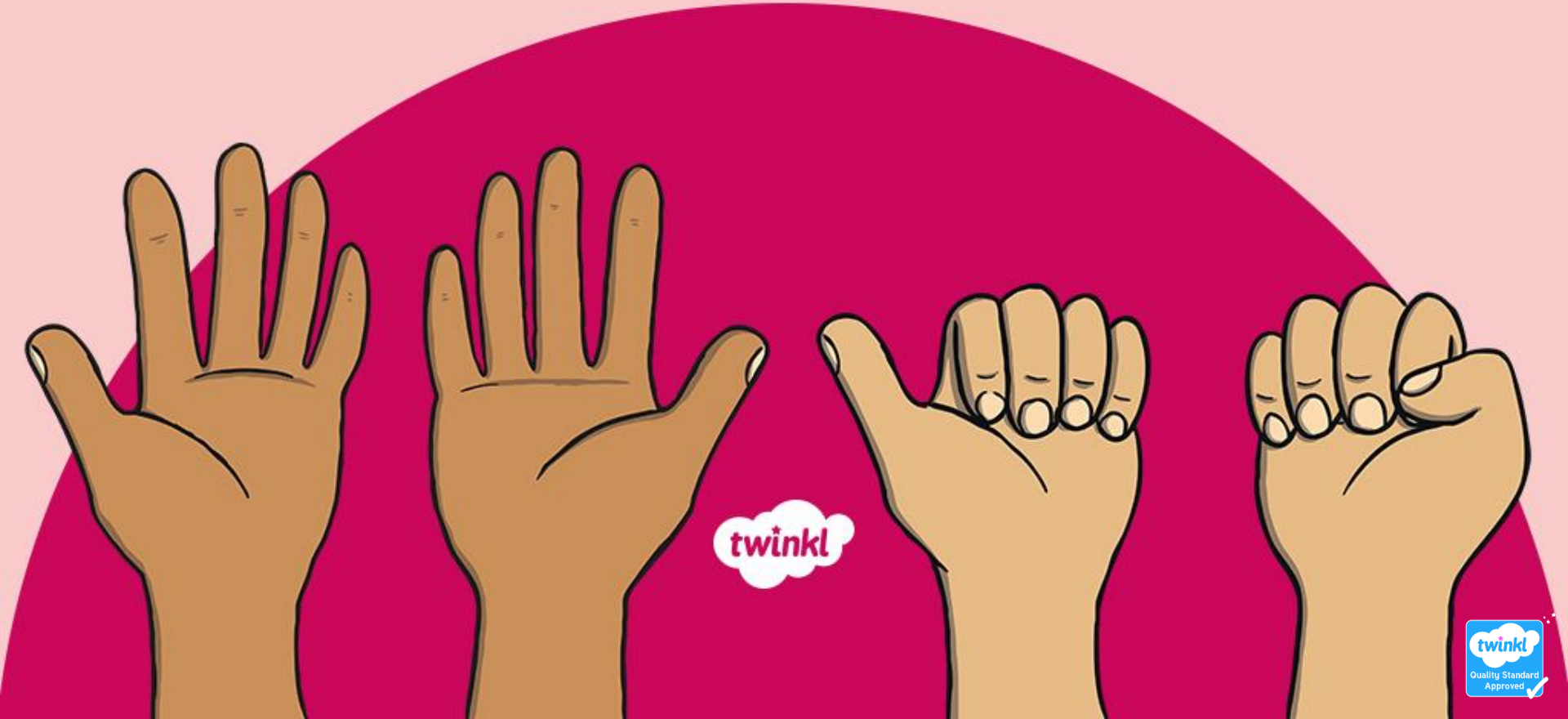

twinkl
Quality Standard Approved

All about the Number...

11

twinkl.com

All about the Number 11

The number 11 can be shown in lots of different ways.

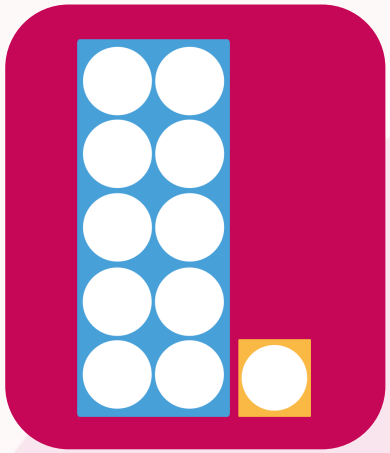

eleven

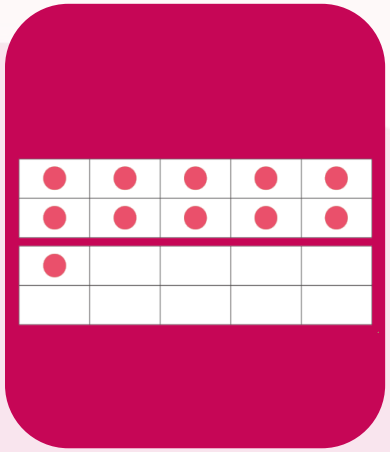

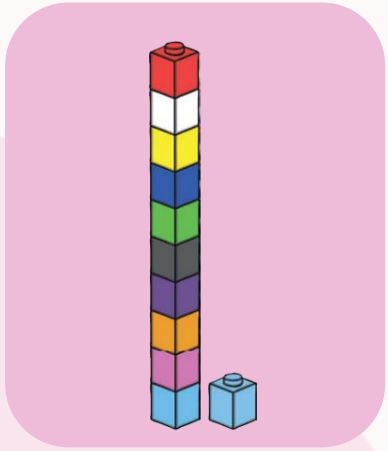

next

twinkl.com

Number Shapes

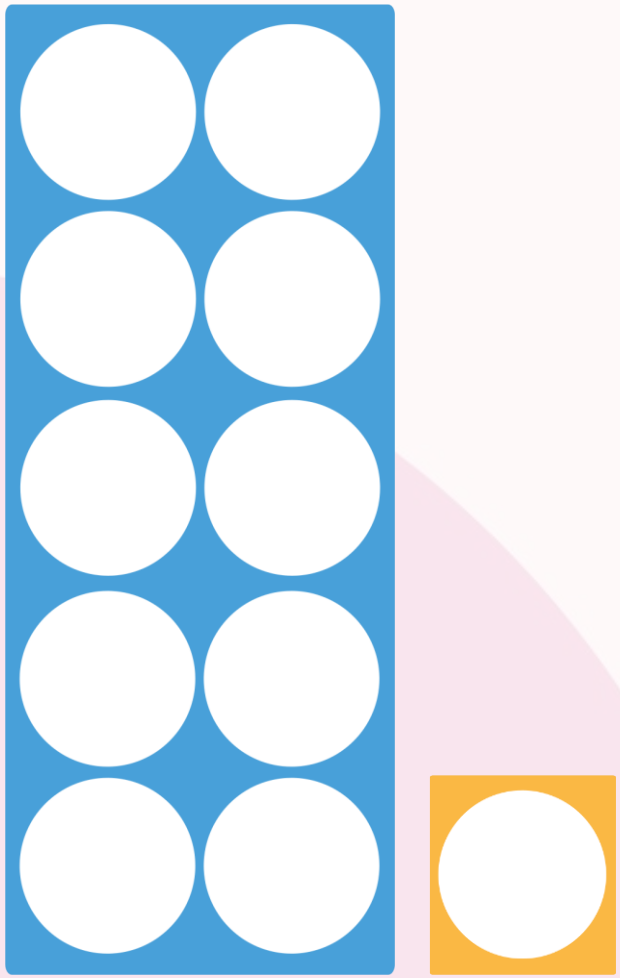

How much is being shown?

Which two number shapes are being used to make 11?

Can you think of two different number shapes that could make 11?

back

twinkl.com

Number Words

Do you know what this word says?

eleven

back

This is the number 11, written as a word.

twinkl.com

Cube Towers

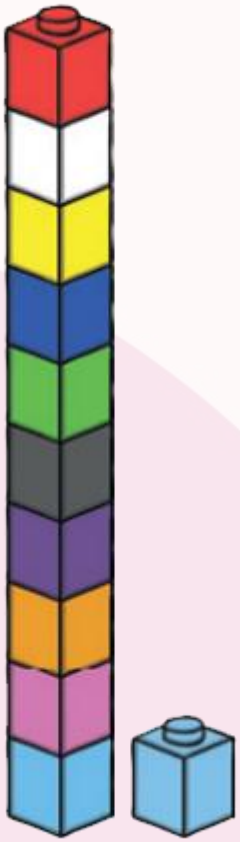

This is the number 11 shown as towers of cubes.

Can you check that there are 11? How can you be sure?

back

twinkl.com

Ten-Frames

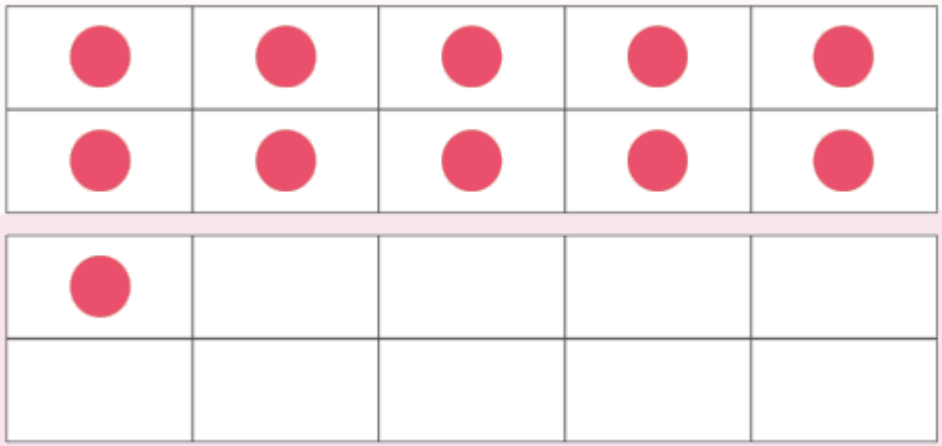

These ten-frames make 11 when they are put together.
How can you be sure they show the number 11?

Is there a different way to fill in the ten-frames and still show 11?

back

twinkl.com

Number Lines

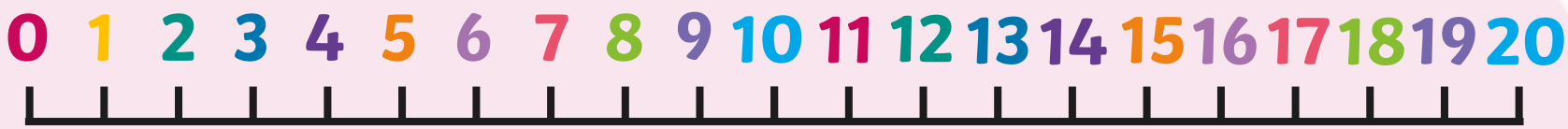

Can you spot the number 11 on the number line?
Which numbers are next to number 11?

Click the hand to reveal the answer!

twinkl.com

Number Lines

How about this number line?

Can you spot the number 11?

Is it in the same place?

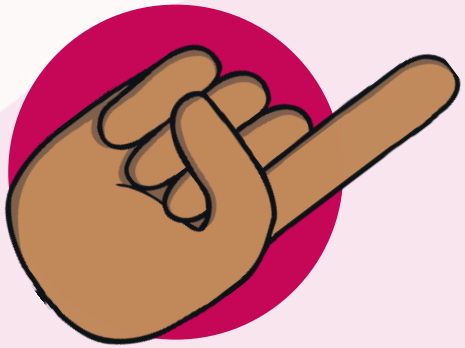

Click the hand to reveal the answer!

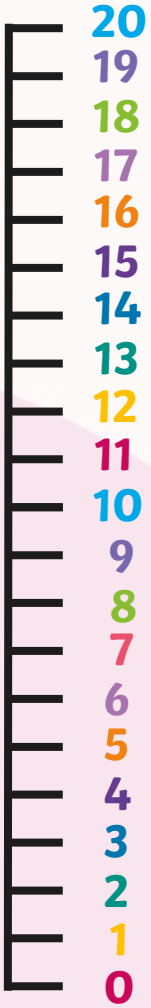

twinkl.com

Let’s Try Together!

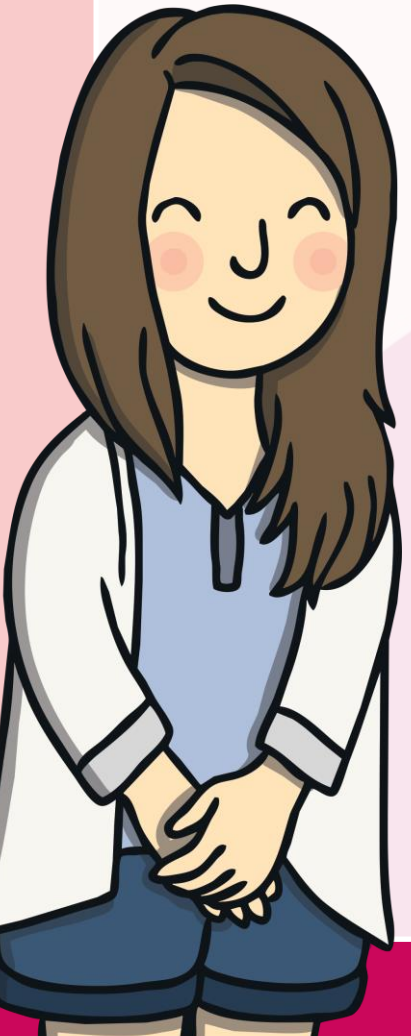

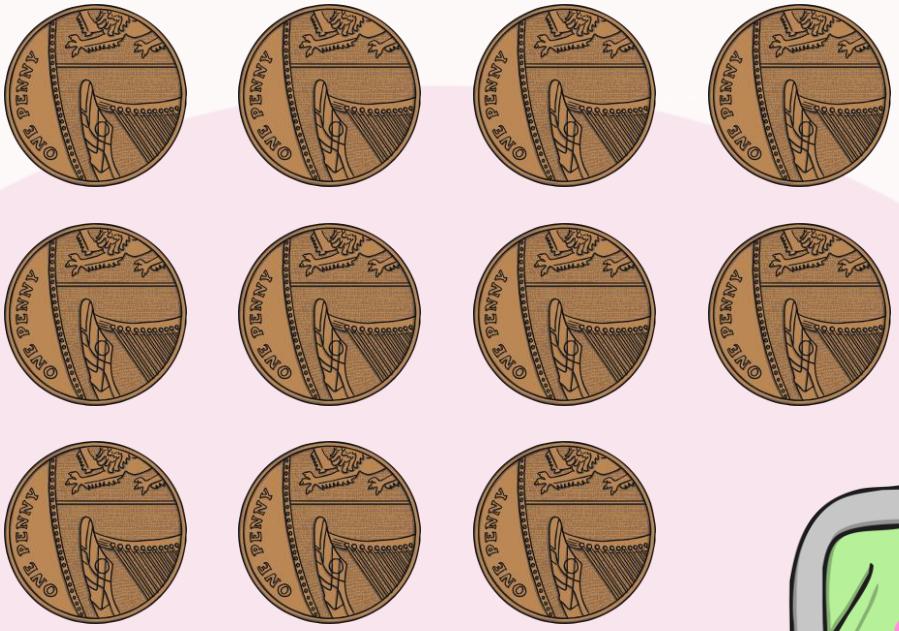

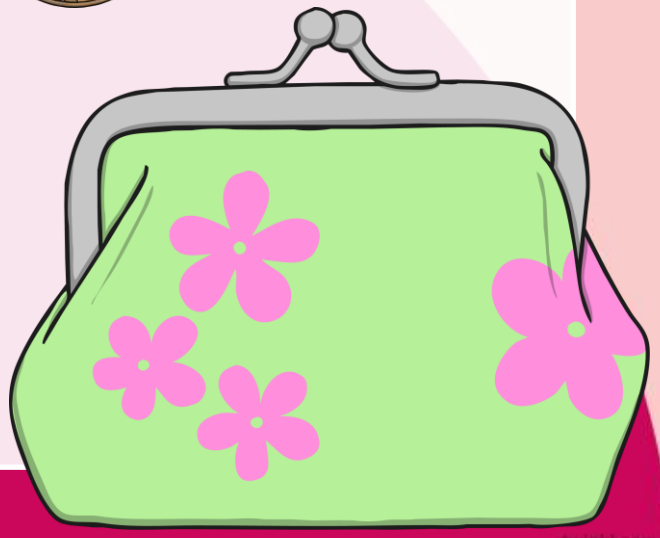

Nancy needs 11 coins to pay the shopkeeper.
Click on the purse until you have 11 coins.

twinkl.com

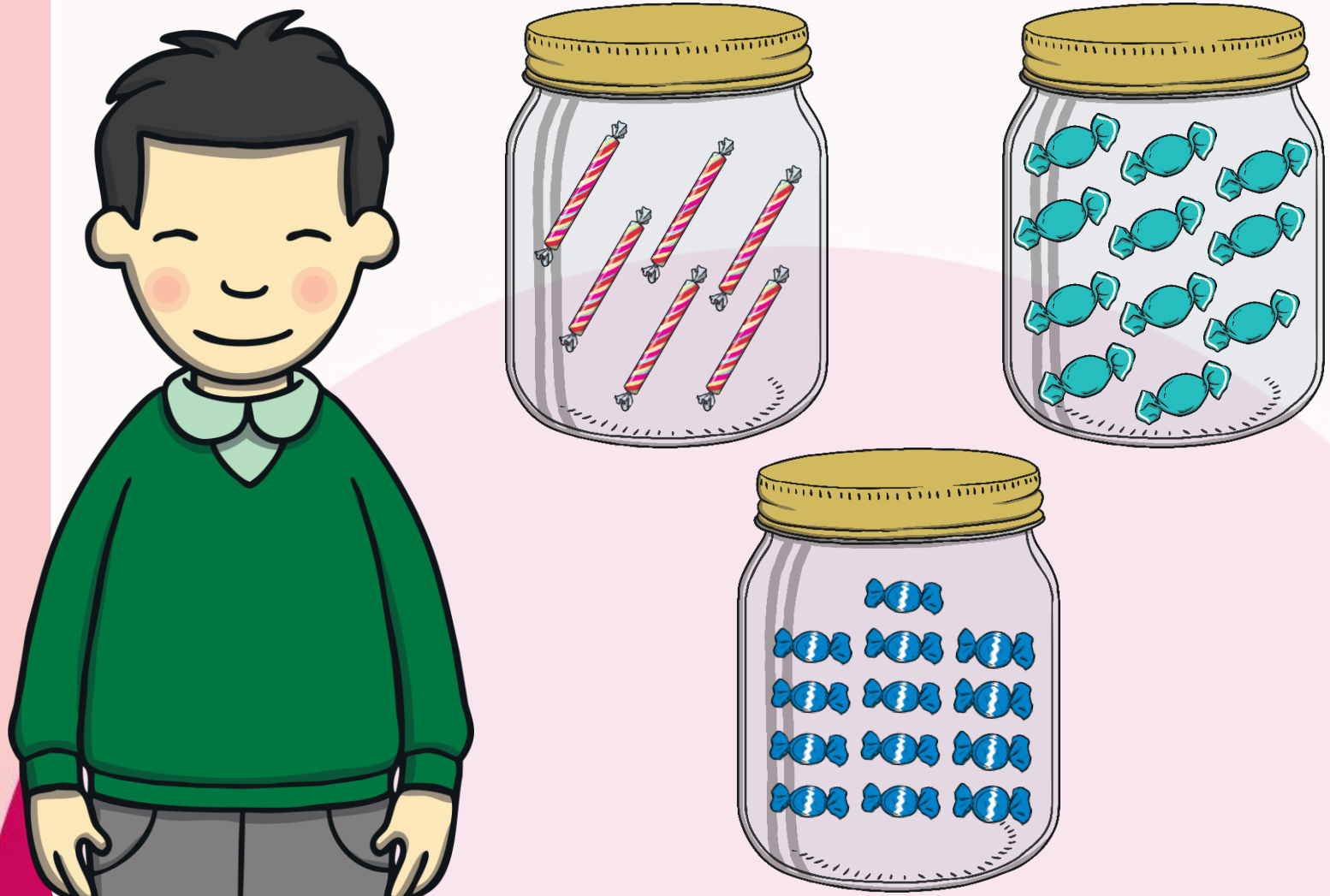

George needs to find the jar of sweets with 11 sweets. Can you help him?

twinkl.com

Numbers as Labels

Have you noticed how numbers can be used for labels too? For example, the number on a bus or the number on a door.

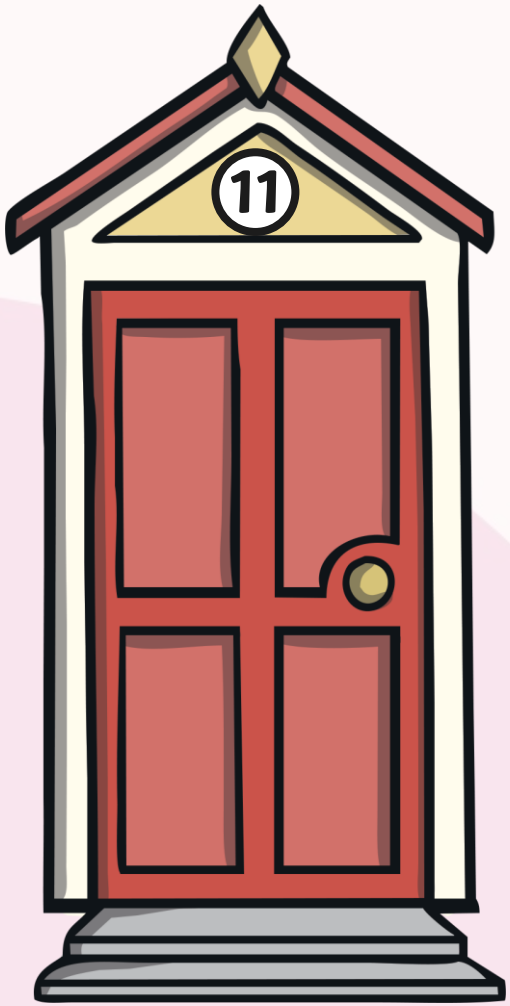

Have you ever seen a house with a number 11 on the door?

twinkl.com

Numbers Everywhere!

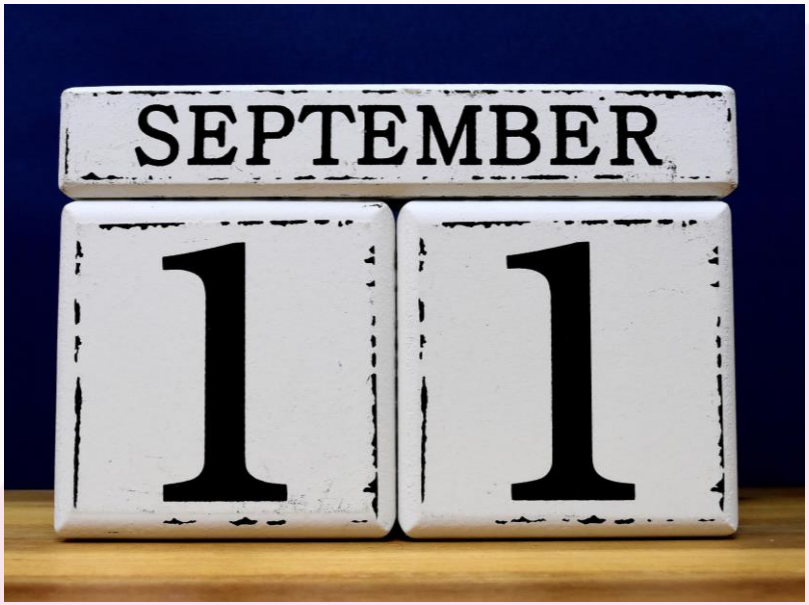

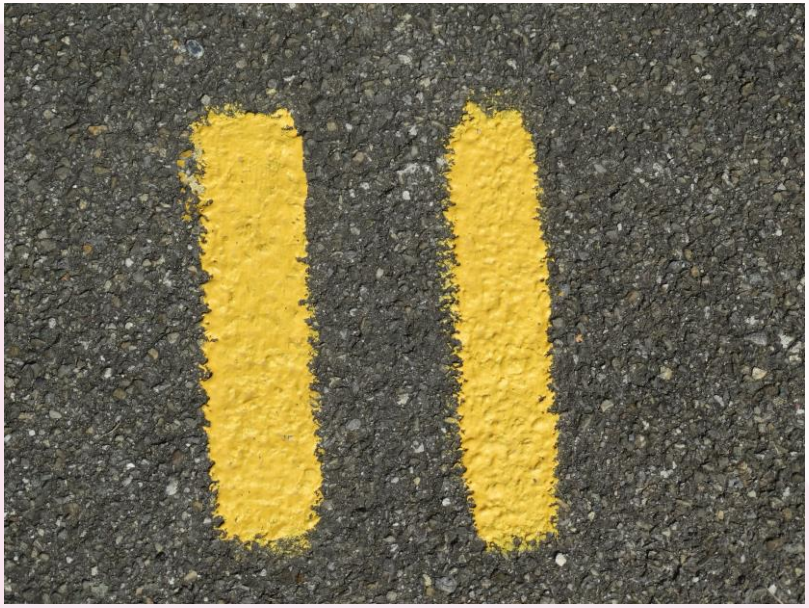

Have you ever looked for numbers in your classroom or on your walk to school? Numbers are everywhere! Can you spot the number 11 in your classroom?

twinkl.com

Number 11 Challenges

Are you ready for a challenge?
Click on the stars to make a challenge appear.

Finished

twinkl.com

Challenge

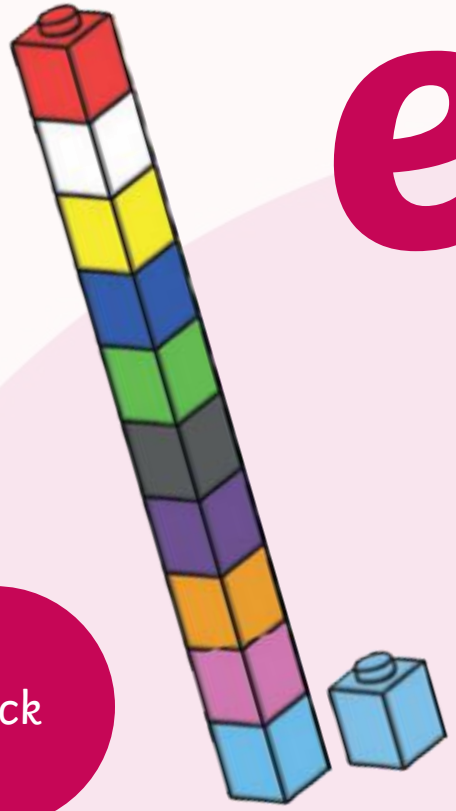

Quickly, find something in the classroom that shows the number 11.

eleven

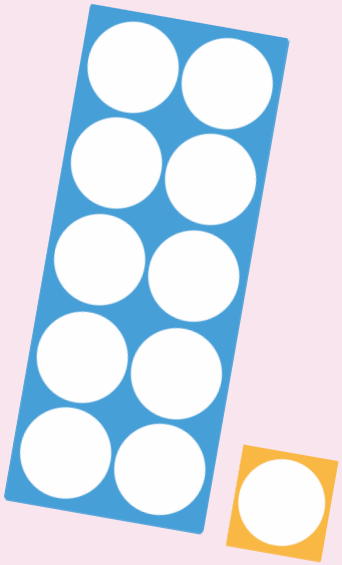

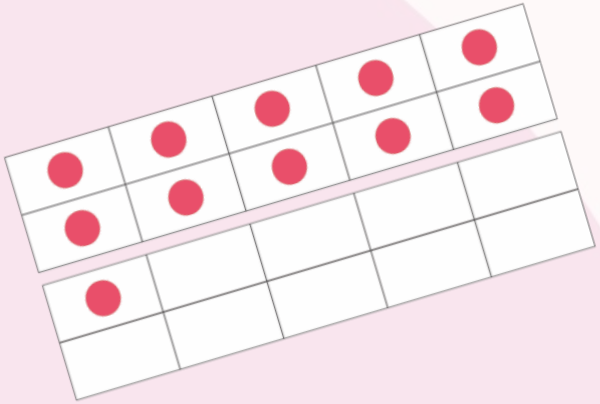

back

twinkl.com

Challenge

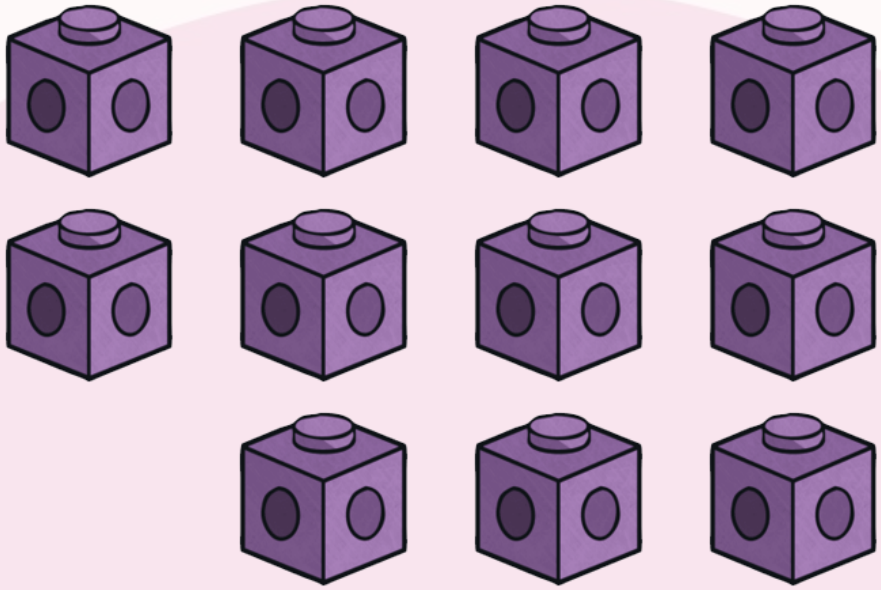

Find 11 small things. Can you make two groups with the 11 things?

How many do you have in each group?

Is there another way?

back

twinkl.com

Challenge

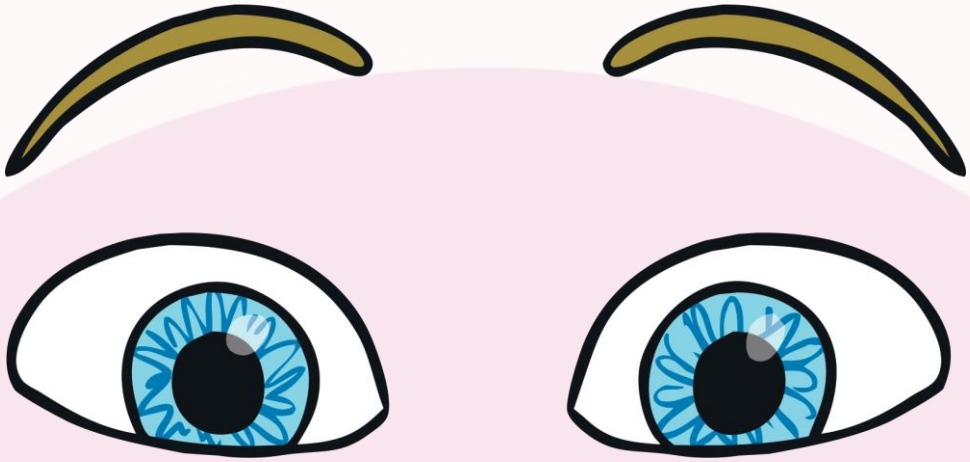

Can you blink 11 times?

back

twinkl.com

Challenge

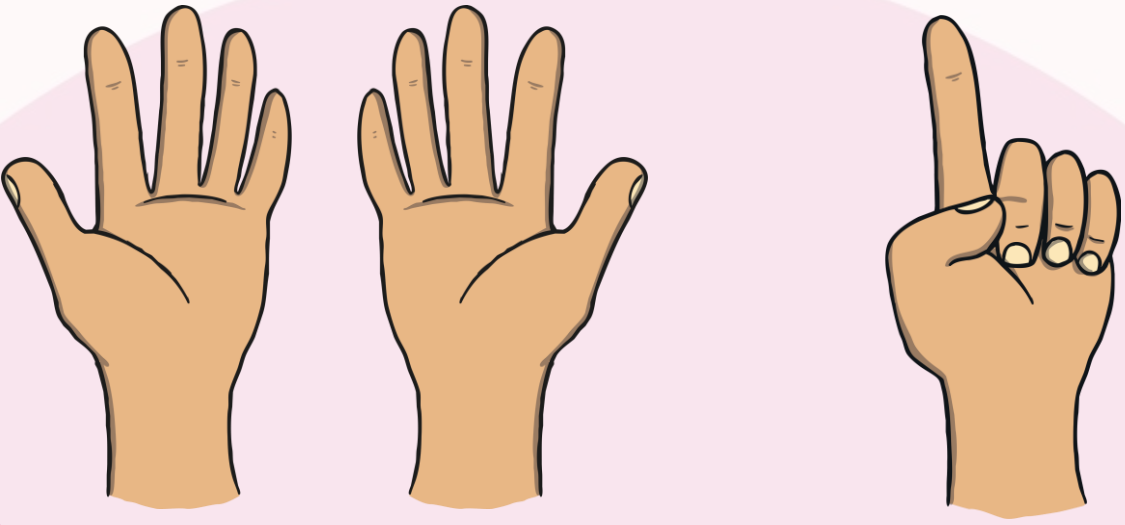

Find a partner.

Together, can you show 11 fingers?

How many different ways can you find?

back

twinkl.com

Congratulations!

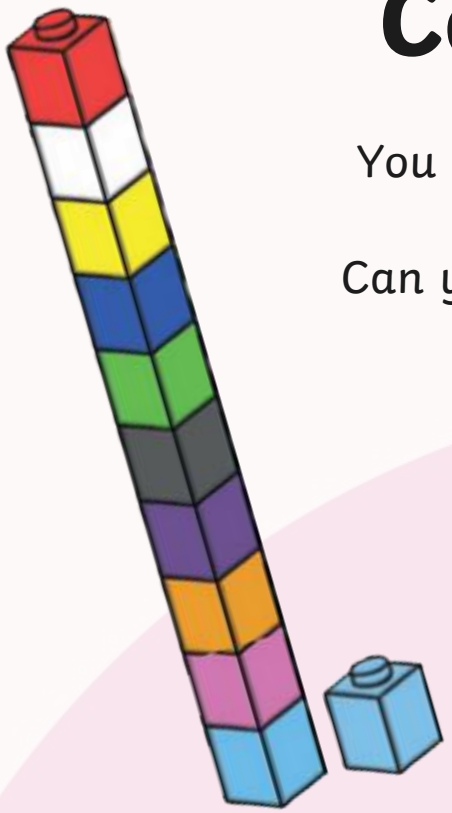

You are now an expert on the number 11.

Can you give yourself 11 pats on the back?

Can you give yourself 11 claps?

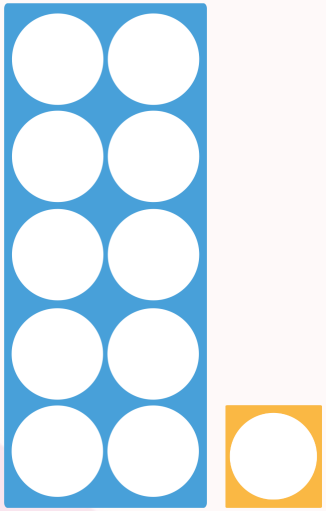

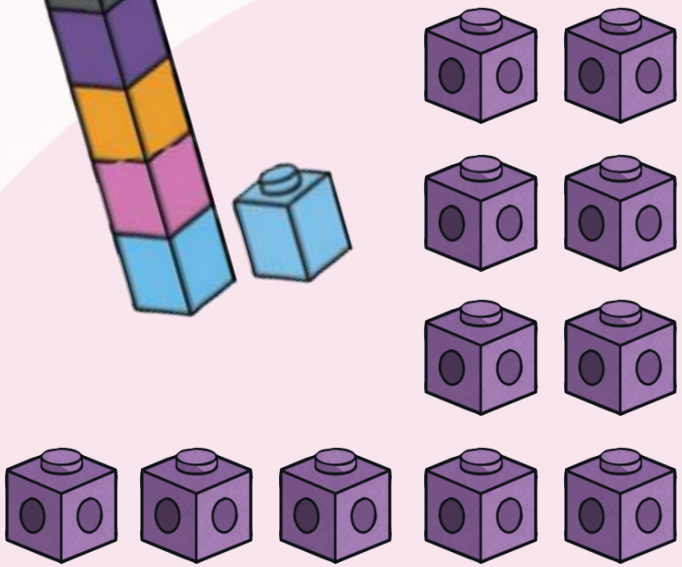

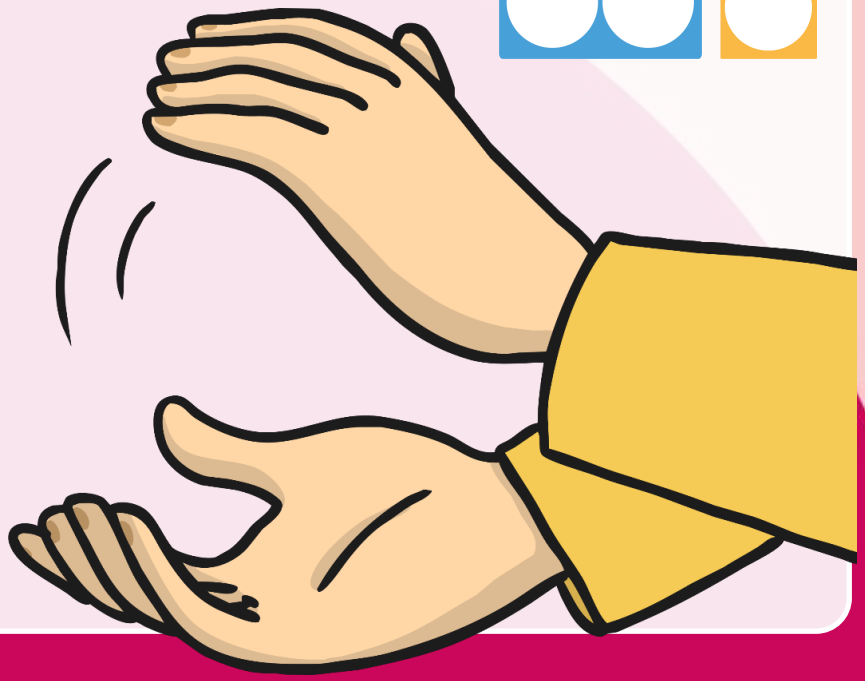

twinkl.com

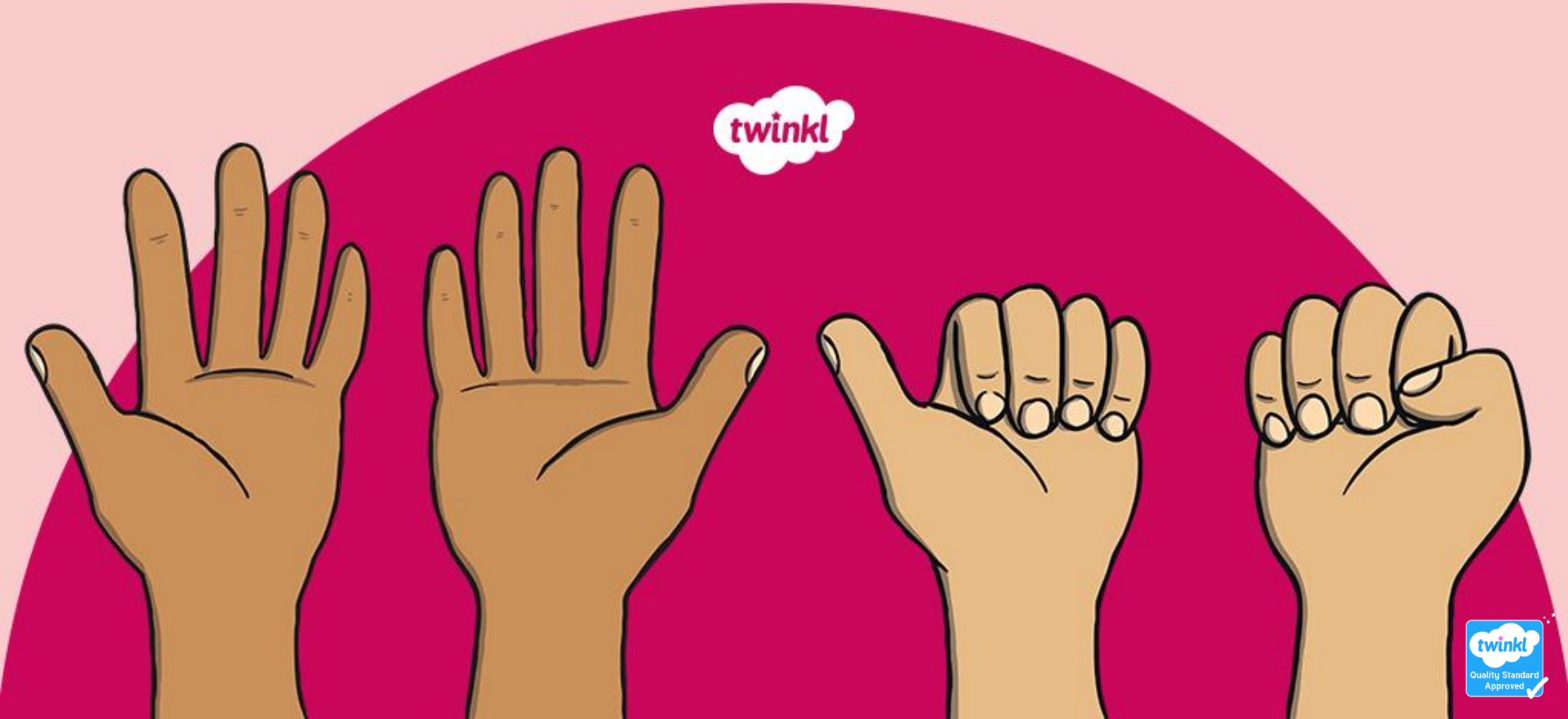
twinkl
twinkl
Quality Standard
Approved