Name : _____

Mrs Stagg's Class Maths Homework

Week given–20.09.21 These are some of the things we will be looking at in our Maths set this week. Here are some questions for you to practise at home and **return next Monday, 27.09.21**

Solve these missing number problems. You may want to use a number line to help you to count on.

44 + __ = 87

59 + ___ = 183

___ + 45 = 291

___ + 138 = 366

16 + __ + 13 = 96

134 = 100 + __ + 14

152 = 120 + __ + 2

Use the column subtraction

1. 579 – 58 =

2. 1789 – 85 =

3. 467 – 328 =

4. 2937 – 253 =

3. 2,562 – 1236 =

4. 6,781 – 2,323 =

5. 9,367 – 4,539 =

6. 23,456 – 17,267 =

Challenge

Fill in the missing digits:

	5	7	
-	1		4
	4	3	5

	7		7
-	1	2	
		3	2

	4	5	2
-		3	
	2	1	6

Super challenge

Check the answers to the following calculations using the inverse. Show all your working.

762 + 345 = 1107

2456- 734 = 1822