ONE TO ONE CORRESPONDENCE

White Rose Maths

GET READY

White Rose Maths

1)

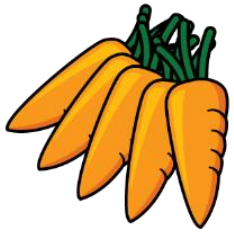

How many carrots?

2) What is one more than 3?

3) What is one less than nine?

4) What number is missing? 9, 8, __ , 6

1)

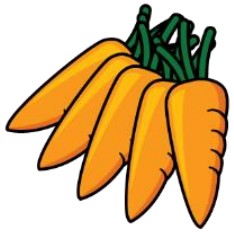

How many carrots?

five

2) What is one more than 3? 4

3) What is one less than nine? 8

4) What number is missing? 9, 8, 7 , 6

LET'S LEARN

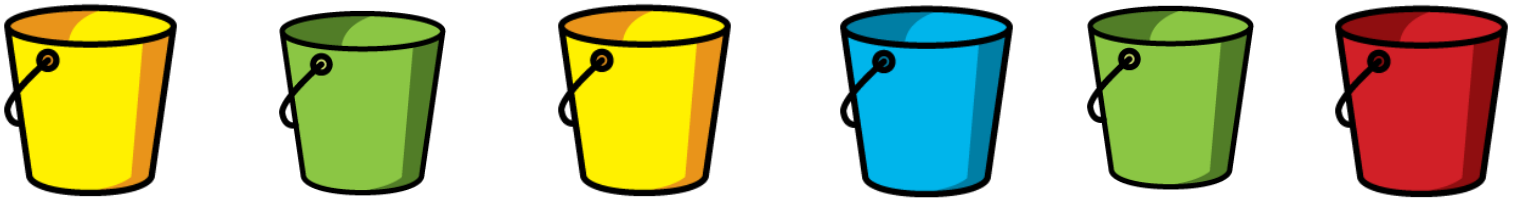

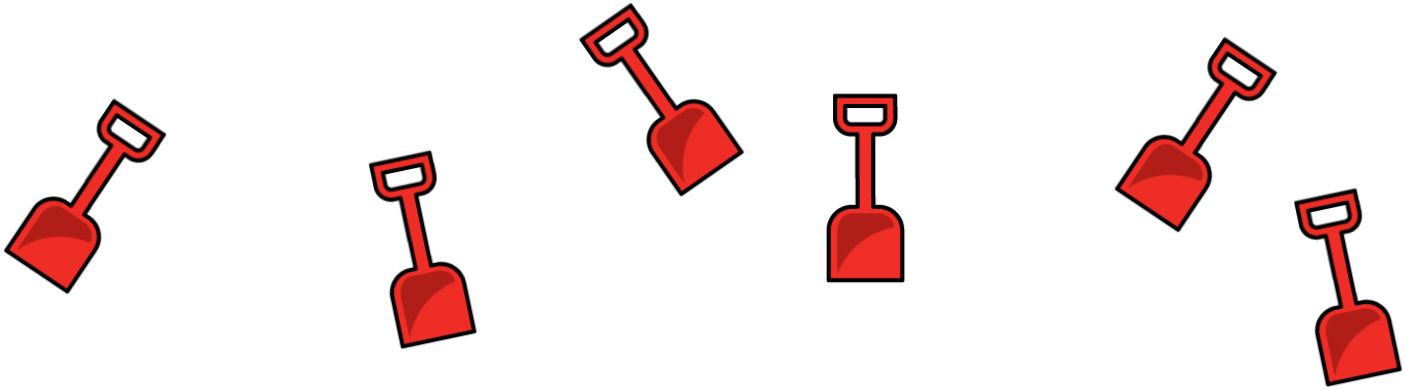

Will every bucket get a spade?

How can we find out?

There are 6 buckets.

There are 6 spades.

YOUR TURN

Have a go at questions 1 and 2 on the worksheet

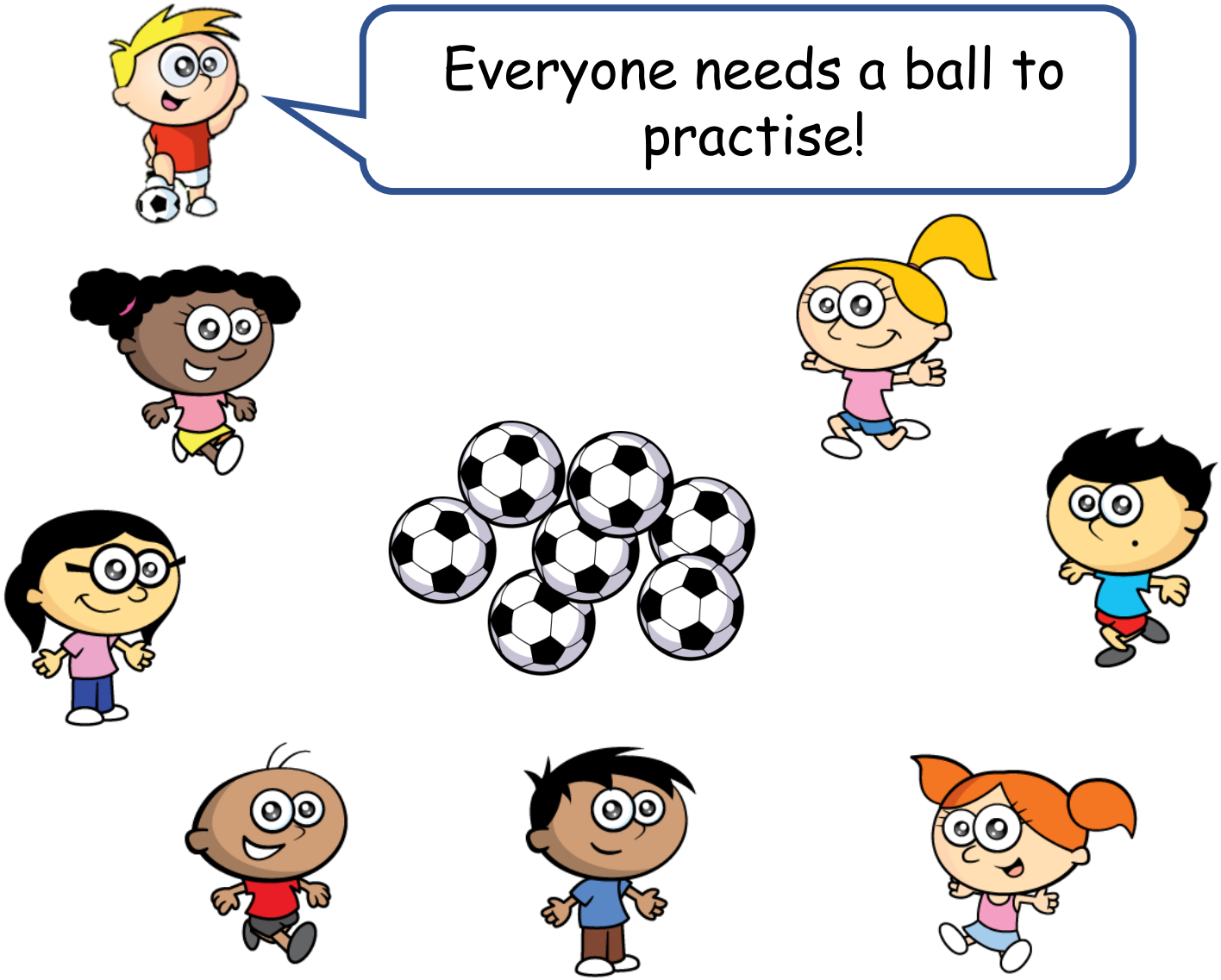
Everyone needs a ball to practise!

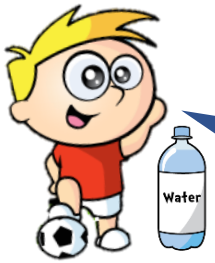

It's time for a drink of water!

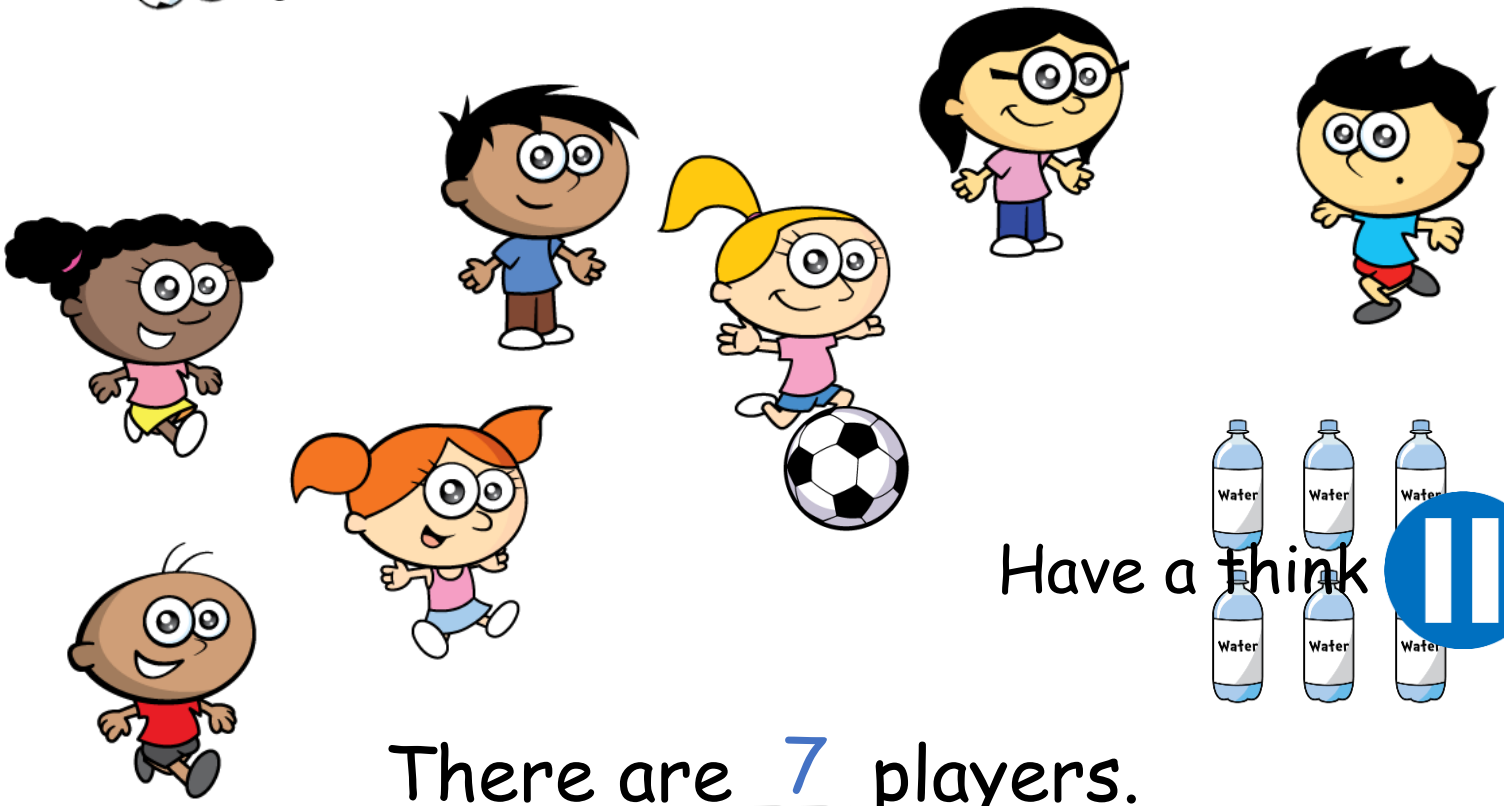

Have a think

There are 7 players.

There are 6 bottles of water.

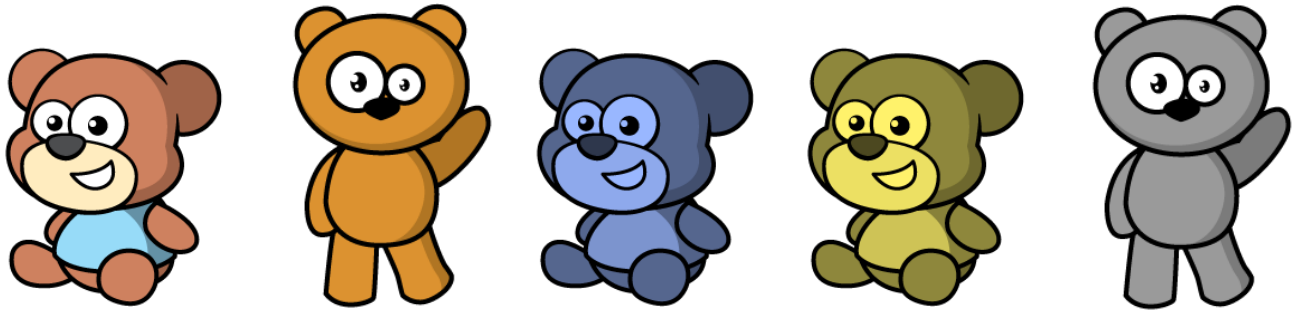

Have a think

There are 5 teddy bears.

There are 6 tarts.

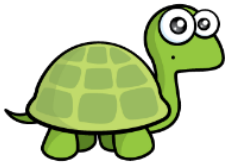

I brought exactly one treat for each teddy bear!

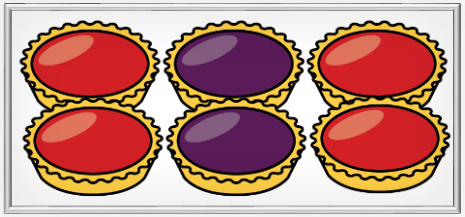

YOUR TURN

Have a go at the rest of the questions on the worksheet