# Order objects

**1** How many children are there in each group?

**A** 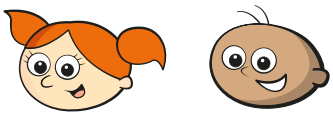

**B** 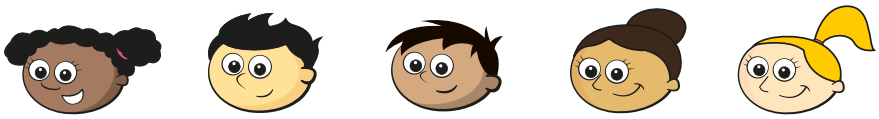

**C** 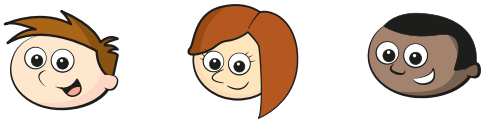

Complete the sentences.

There are ☐ children in group A.

There are ☐ children in group B.

There are ☐ children in group C.

The smallest group is ____.

The greatest group is ____.

**2**

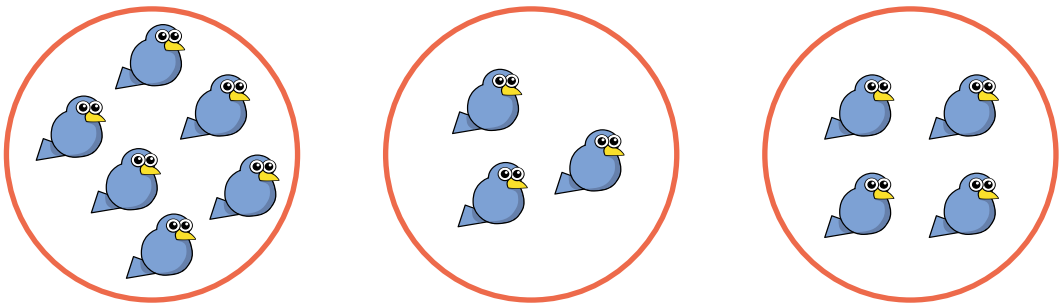

A B C

Complete the sentences.

The greatest group is ____.

The _____ group is B.

**3**

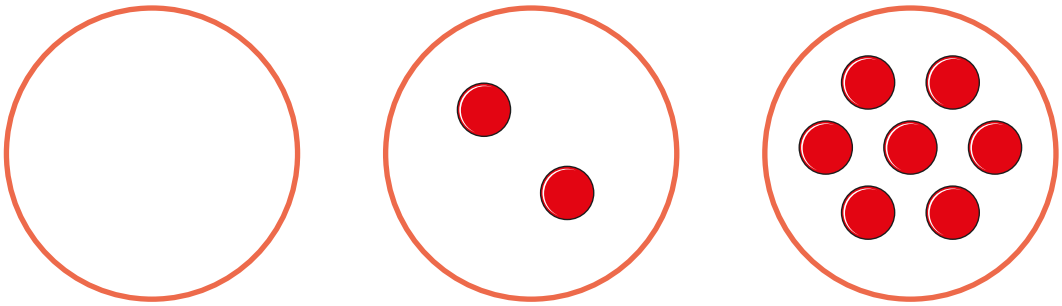

Draw counters in group A to make:

- group B the smallest
- group C the greatest.

A B C

Is there more than one answer?

Find them all.

© White Rose Maths 2019

Whitney, Jack and Mo are playing a game.

They each have to collect some sticks.

Whoever collects the most sticks wins.

- Whitney collects 5 sticks
- Jack collects 7 sticks
- Mo collects fewer sticks than Whitney.

Who has won?

How many sticks could Mo have collected?